WORKSHEET123.com

Name: _____

# Long vs Short

Size Comparison Worksheet. Answer the questions by circling the correct picture.

**Which is shorter?**

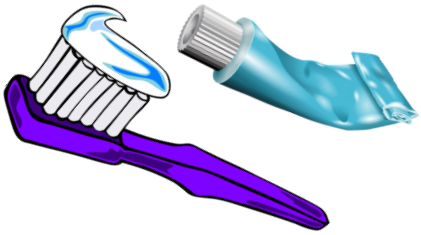

**Which is longer?**

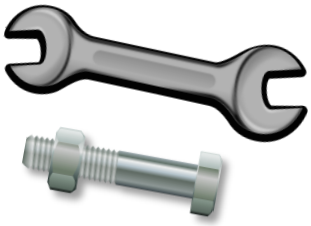

**Which is longer?**

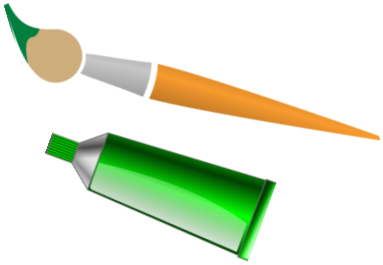

**Which is shorter?**

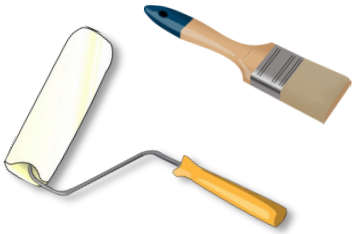

**Which is longer?**

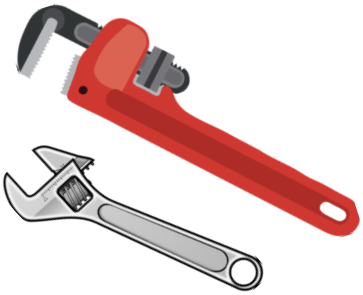

**Which is shorter?**

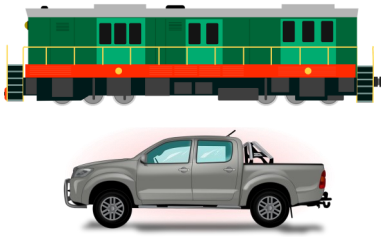